Date : ____/____/____

Bhagirathi Bal Shiksha Sadan Sec. School
Worksheet

Sub - Maths

Class - U.K.G.

Ascending and Descending Orders

1. Ascending Order :-

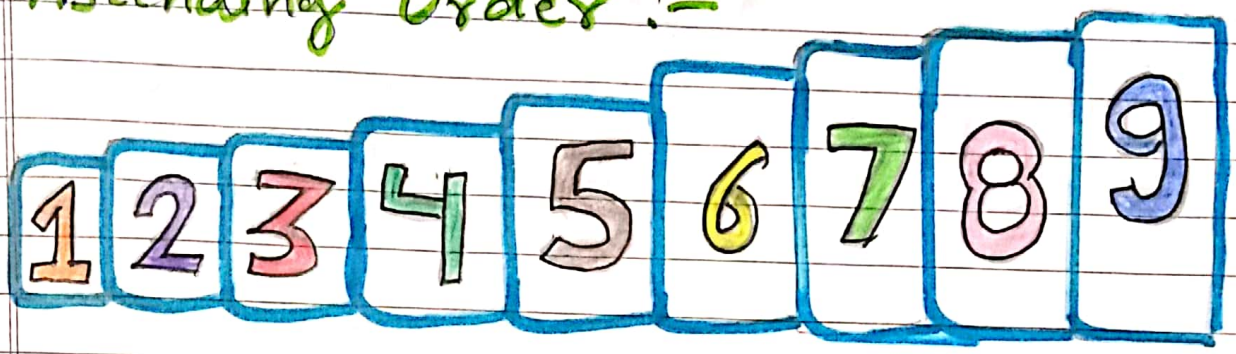

We see that the number increases as we go up the boxes.
So, we may say that the numbers are in Ascending Order.

2. Arrange in ascending Order :-

(i)

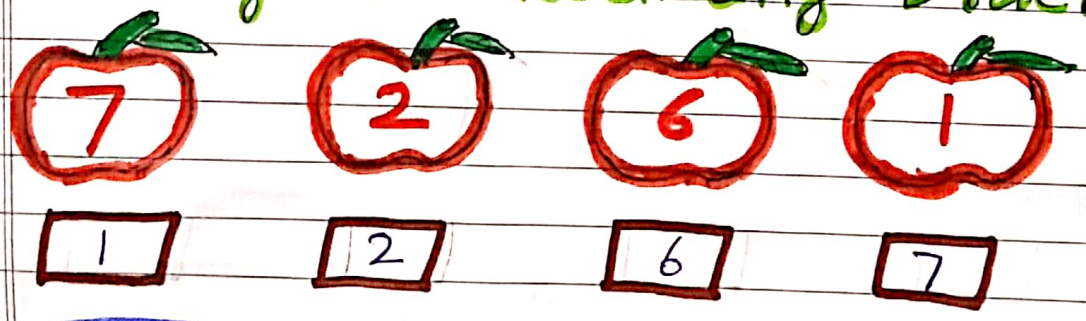

(ii)

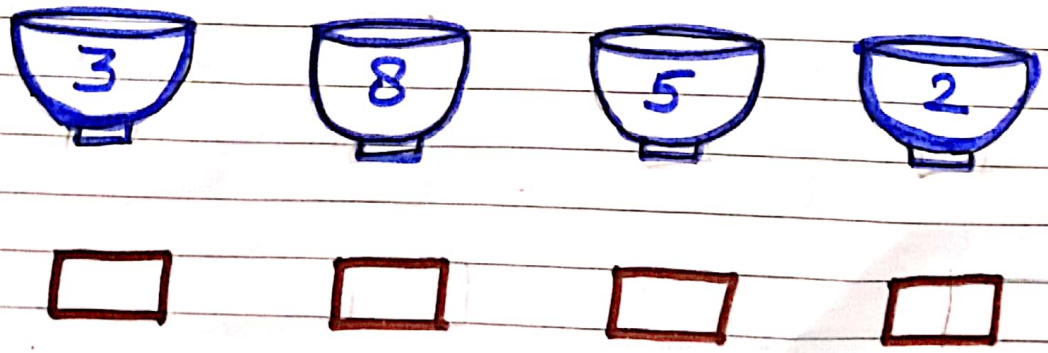

Scanned with CamScanner

Date : ___/___/___

(iii) 11 13 12 14

☐ ☐ ☐ ☐

3. Descending Order :-

9 8 7 6 5 4 3 2 1

We see that the number decreases as we go down the boxes. So, we may say that the numbers are in Descending order.

4. Arrange in descending Order:-

(i) 8 5 9 3

9 8 5 3

Scanned with CamScanner

Date : ____/____/____

(ii)

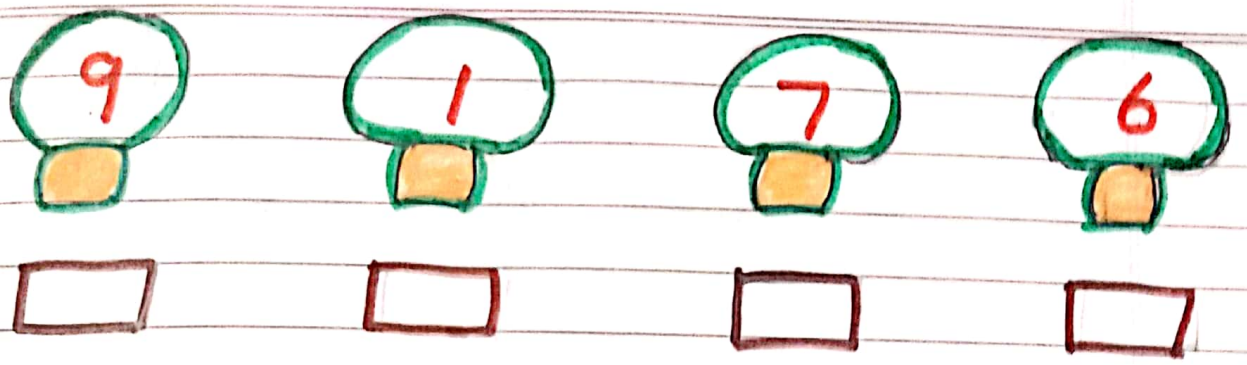

(iii)

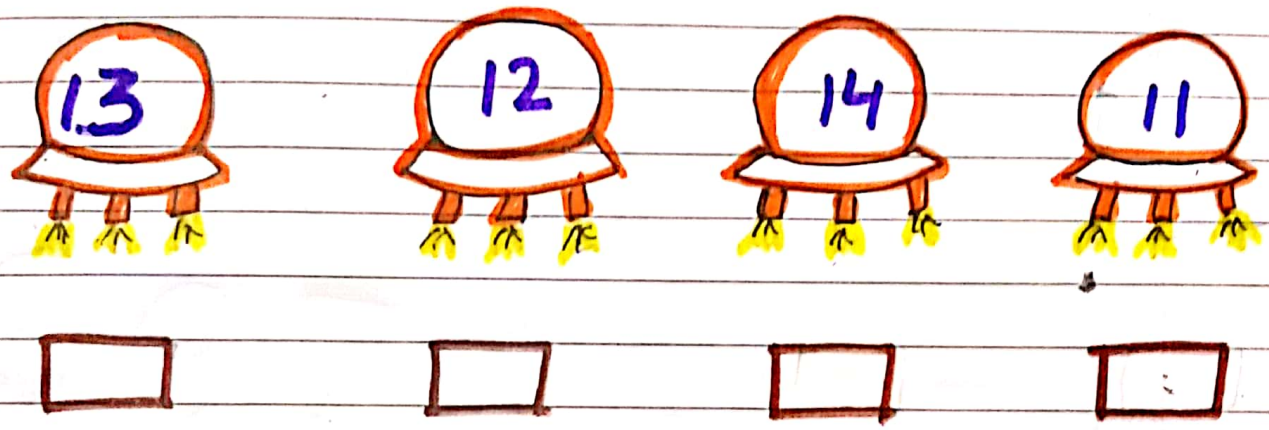

Scanned with CamScanner